Self-Quiz 4 Questions

<u>Activity Five: GAEVAL</u>

Which of the following flags indicates that no splice sites were confirmed, but that there is some alignment (within the exon boundaries)?

A.
B.
C.
D.
E.

Which of the following flags indicates that all splice sites are aligned, however there are some gaps in the coverage between splice sites

A.
B.
C.
D.
E.

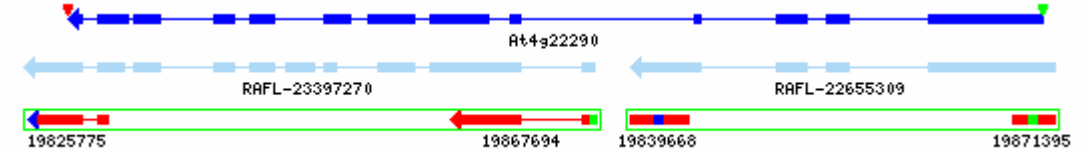

Which flag should be assigned to this annotation?

File name: fission

A.
B.
C.
D.

PDF created with pdfFactory trial version www.pdffactory.com

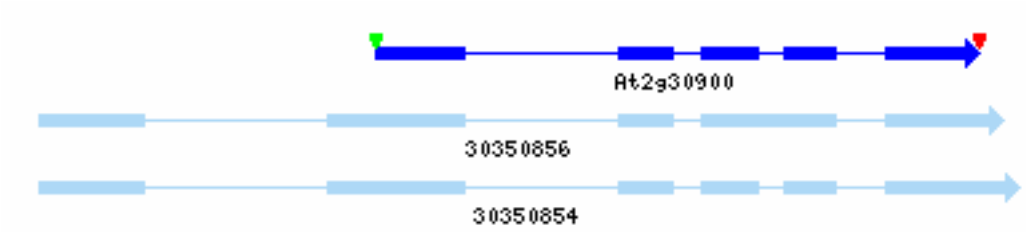

File name: unext

Which flag should be assigned to the above annotation?

A. 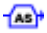

B. 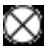

C. 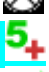

D. 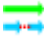

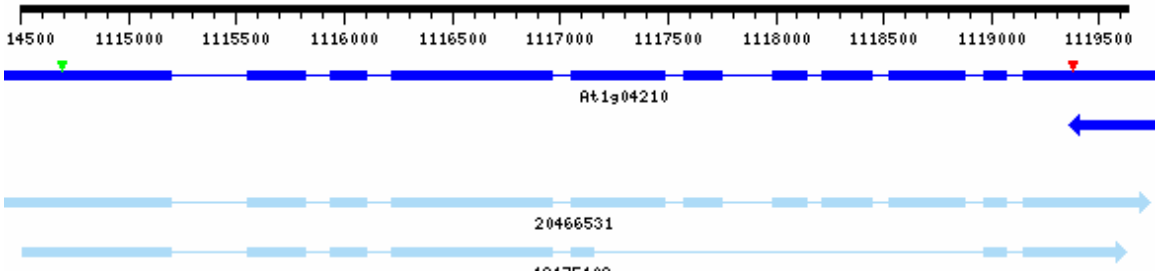

File name: imagesplice

Which flag should be assigned to the above annotation?

A. 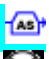

B. 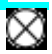

C. 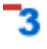

D. 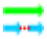

PDF created with pdfFactory trial version www.pdffactory.com

Self-Quiz 4 Questions

<u>Activity Five: GAEVAL</u>

Which of the following flags indicates that no splice sites were confirmed, but that there is some alignment (within the exon boundaries)?

A. 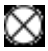
B. 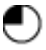
C. 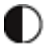
D. 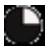
E. 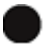

Which of the following flags indicates that all splice sites are aligned, however there are some gaps in the coverage between splice sites

A. 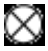
B. 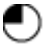
C. 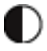
D. 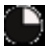
E. 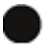

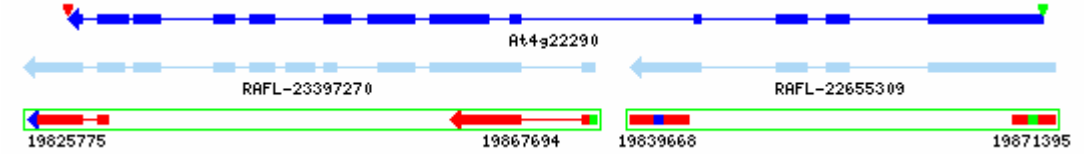

Which flag should be assigned to this annotation?

File name: fission

A. 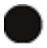
B. 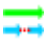
C. 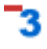
D. 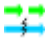

PDF created with pdfFactory trial version www.pdffactory.com

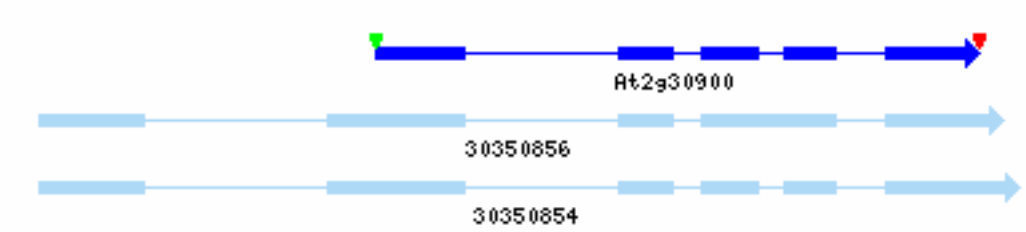

File name: unext

Which flag should be assigned to the above annotation?

A. 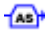

B. 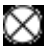

C. 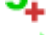

D. 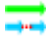

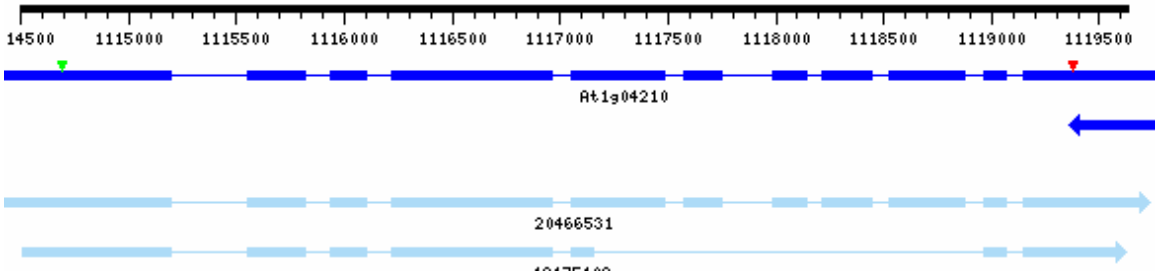

File name: imagesplice

Which flag should be assigned to the above annotation?

A. 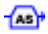

B. 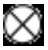

C. 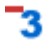

D. 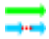

PDF created with pdfFactory trial version www.pdffactory.com